MiSP Photosynthesis Worksheet #1, L2

Name _____ Date_____

Guided Notes

1.

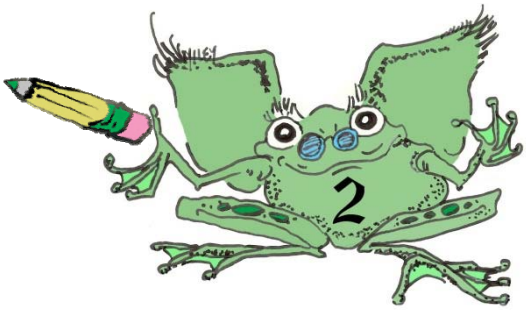

You will see several demonstrations about aspects of photosynthesis. Complete the chart below as your teacher shows you the demonstrations:

Labeled Sketch of Demonstration	Observations	What does this demonstration show about photosynthesis?

2.

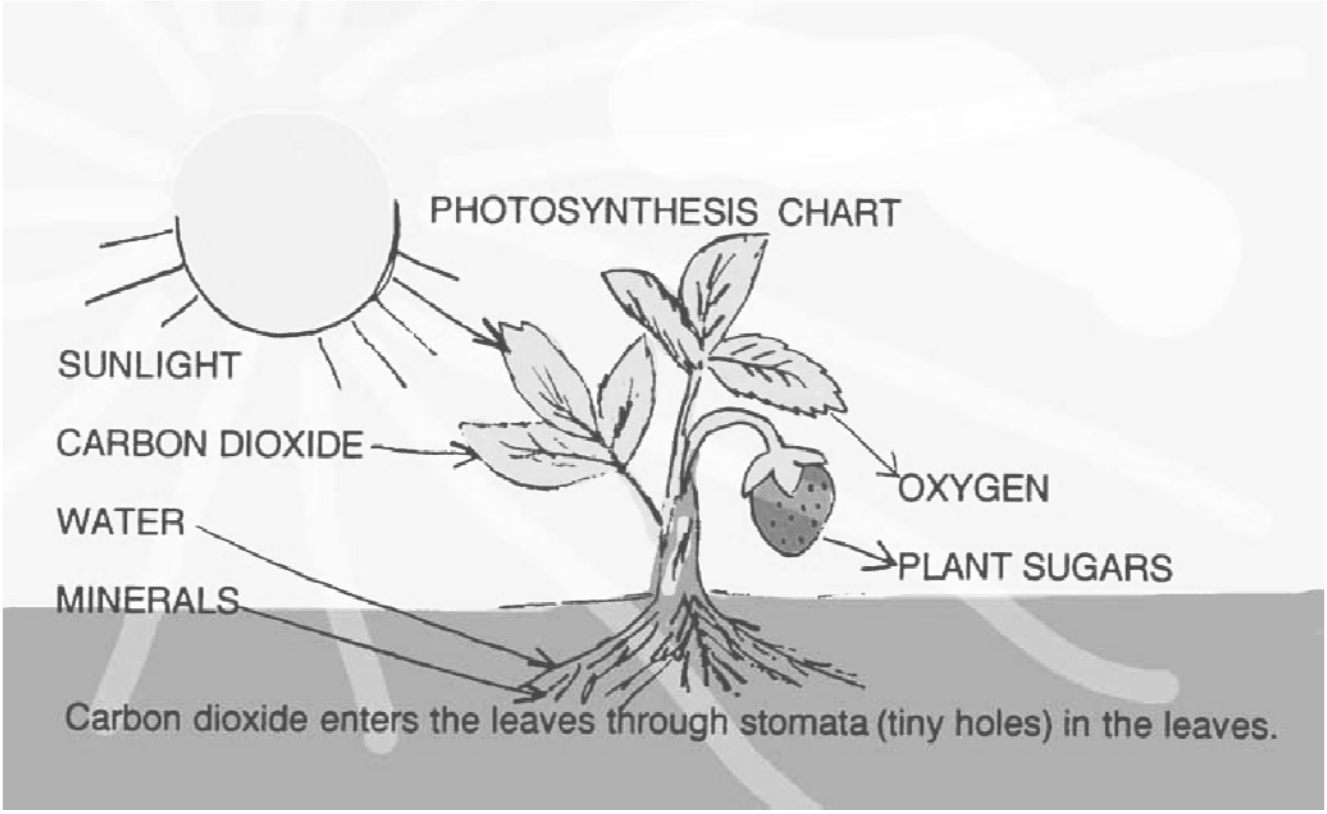

A simple diagram of photosynthesis

3.

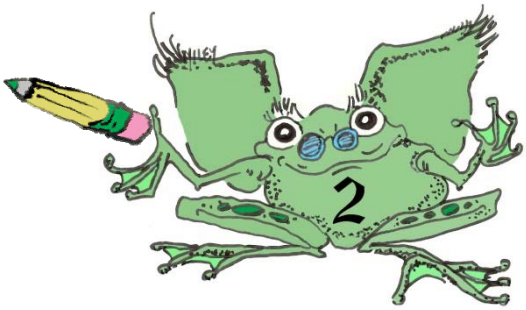

Formula for photosynthesis

4.

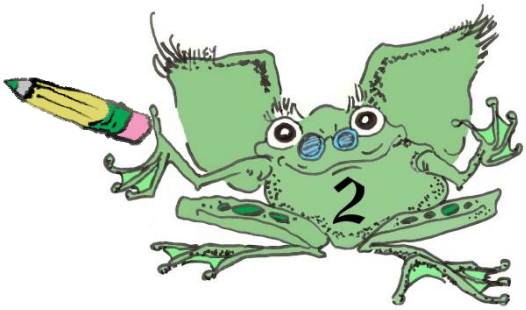

Notes about photosynthesis

Plants _____ (do what?) _____(when?)

What happens?

_____

_____

_____

_____