MiSP Weather — Wind Speed and Direction Worksheet #1 L1–L3

Name _____ Date _____

NOTES — SEA AND LAND BREEZES

Sea Breeze

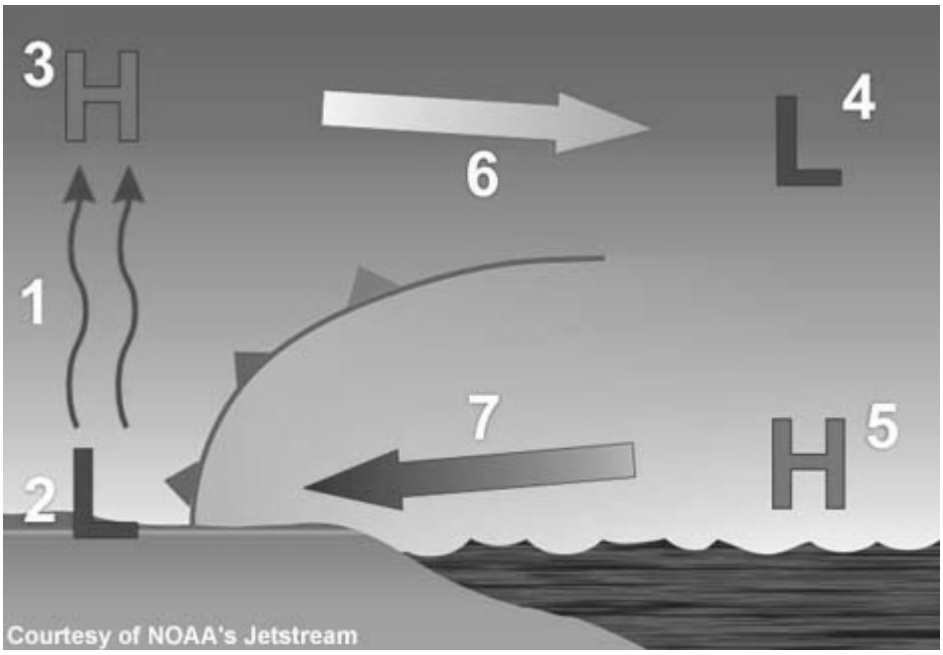

Write a description of what happens at each place indicated by a number in the diagram above.

1. _____

_____

2. _____

_____

3. _____

_____

4. _____

_____

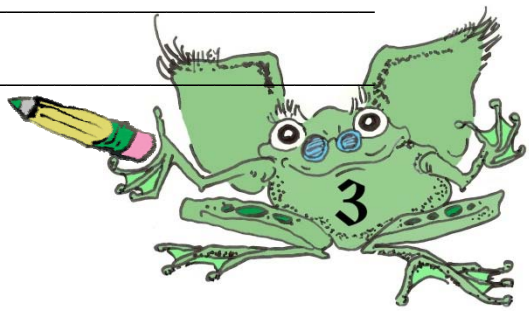

5. _____

_____

6. _____

_____

7. _____

_____

Land Breeze

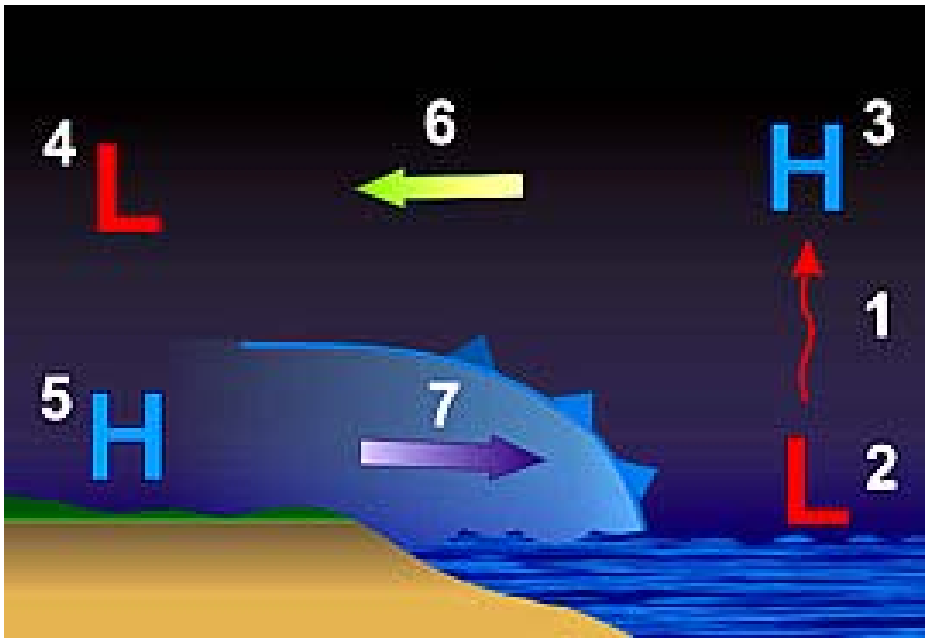

Write a description of what happens at each place indicated by a number in the diagram on the previous page.

1. _____

_____

2. _____

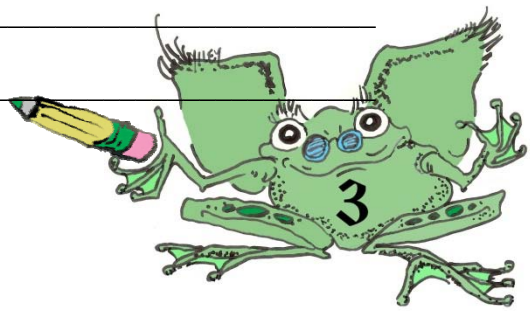

3. _____

4. _____

5. _____

6. _____

7. _____

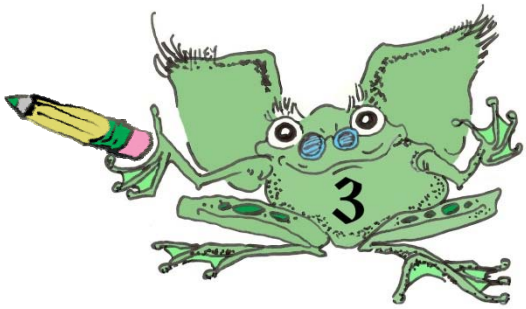